Find a quarter (2)

Maths worksheets from urbrainy.com

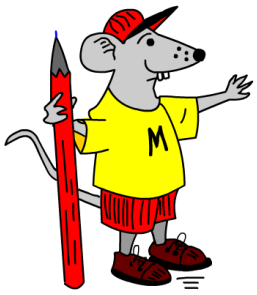

Cross out the shapes that do not have a quarter coloured in.

1.

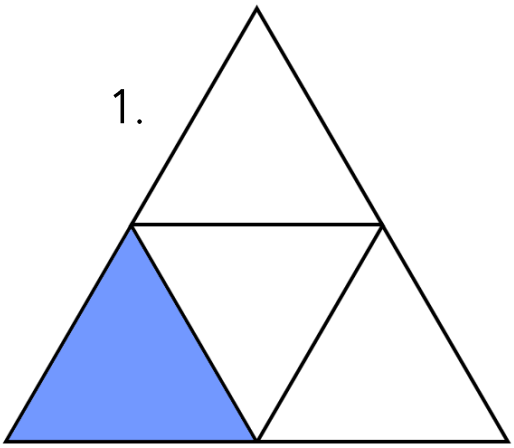

2.

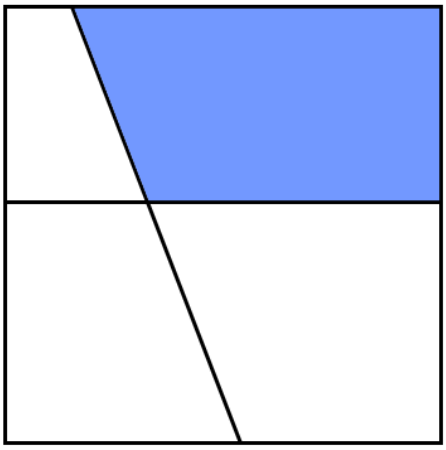

3.

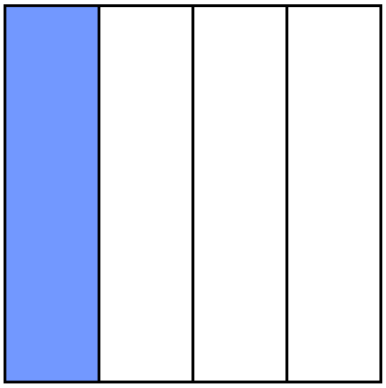

4.

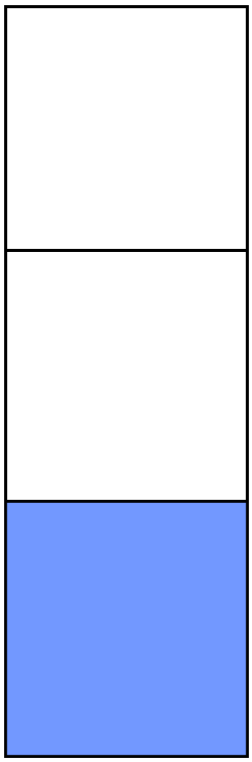

5.

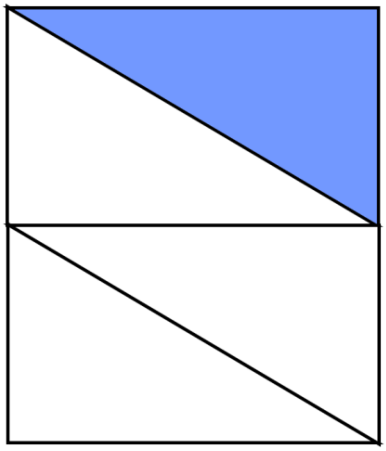

Name:

© URBrainy.com

Find a quarter (2)

Maths worksheets from urbrainy.com

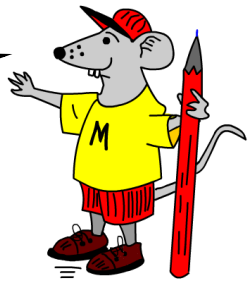

Cross out the shapes that do not have a quarter coloured in.

1.

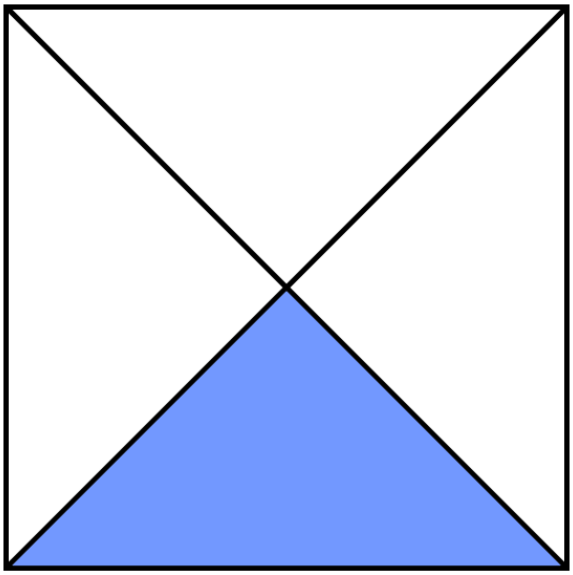

2.

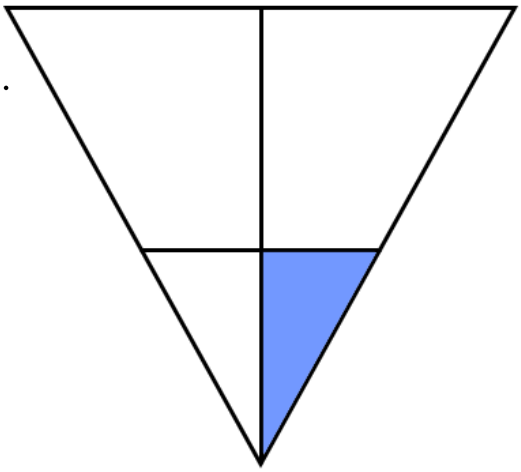

3.

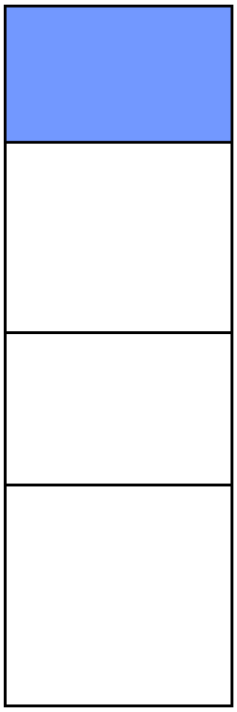

4.

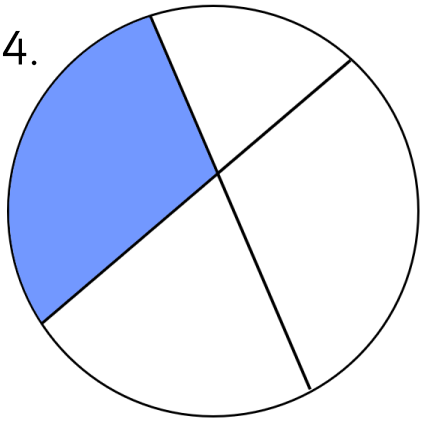

5.

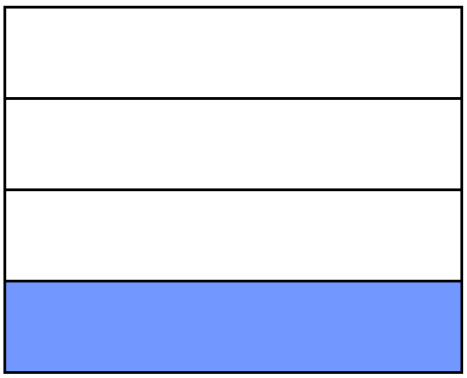

Name:

© URBrainy.com

Find a quarter (2)

Maths worksheets from urbrainy.com

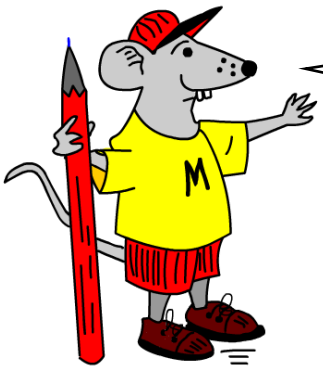

Cross out the shapes that do not have a quarter coloured in.

1.

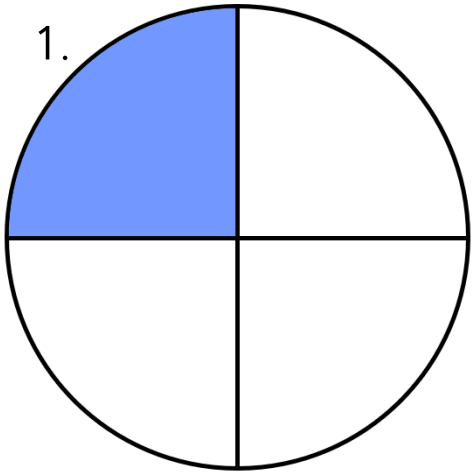

2.

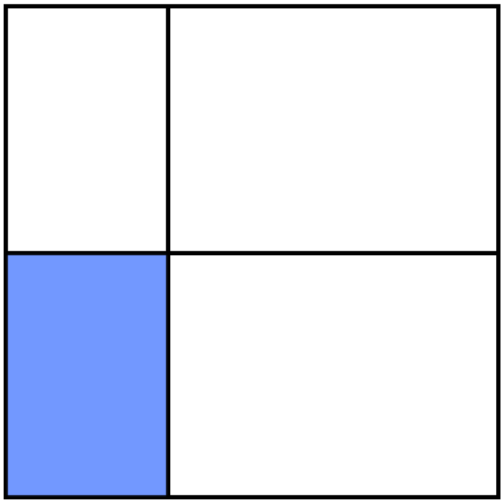

3.

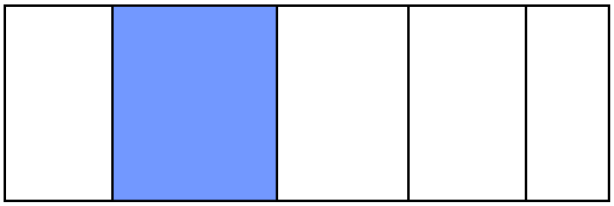

4.

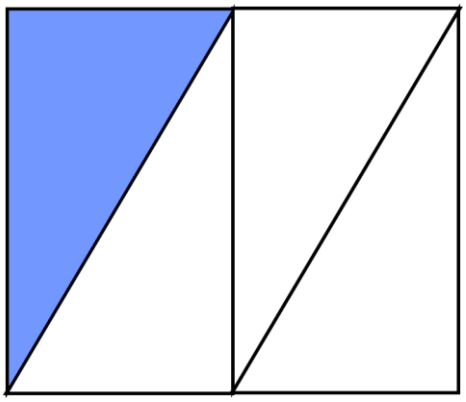

5.

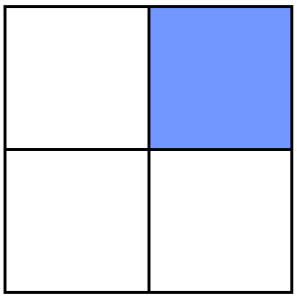

Name:

© URBrainy.com

Answers:

Page 1
Shapes numbered 2 and 4 should be crossed out.

Page 2
Shapes numbered 2, 3 and 4 should be crossed out.

Page 3
Shapes numbered 2 and 3 should be crossed out.

© URBrainy.com