Halving small numbers (2)

Maths worksheets from urbrainy.com

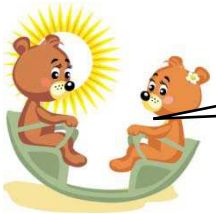

Draw **half** the number of shapes shown in the boxes.

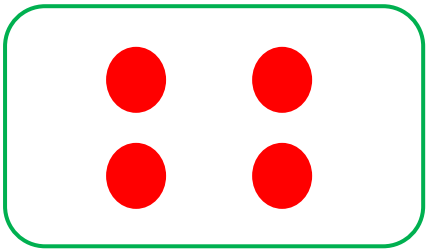

Half

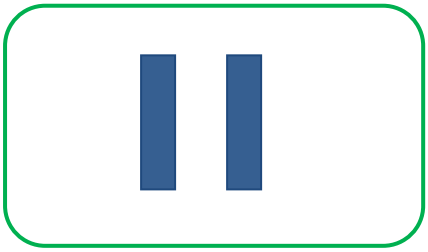

Half

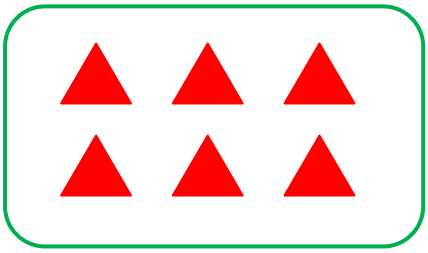

Half

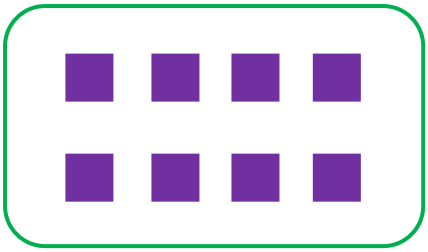

Half

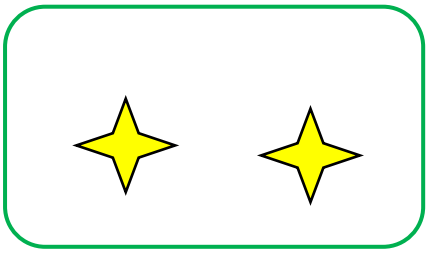

Half

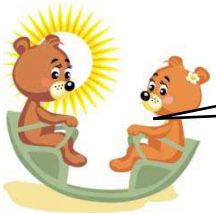

Draw **half** the number of shapes shown in the boxes.

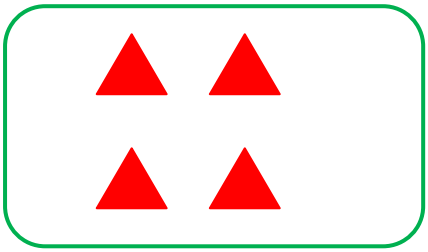

Half

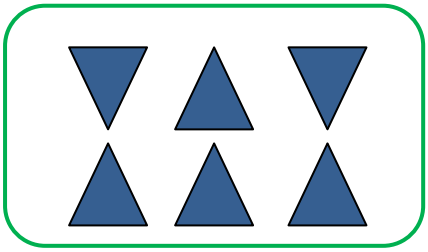

Half

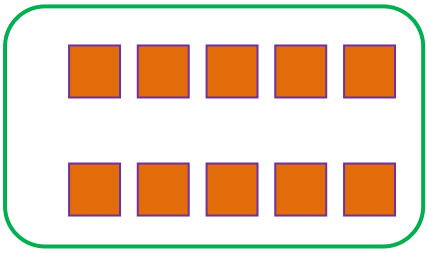

Half

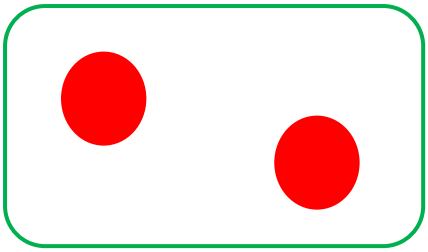

Half

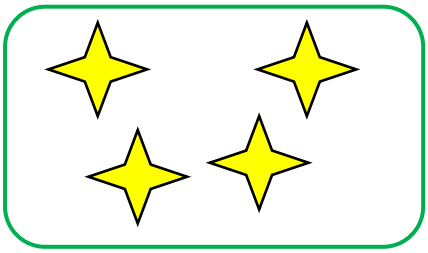

Half

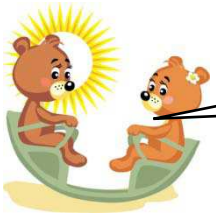

Draw **half** the number of shapes shown in the boxes.

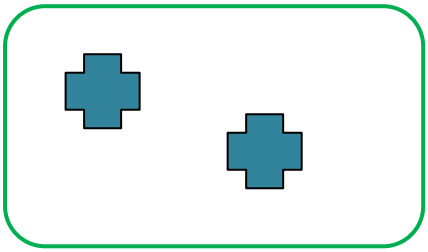

Half

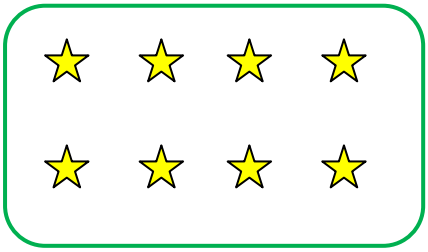

Half

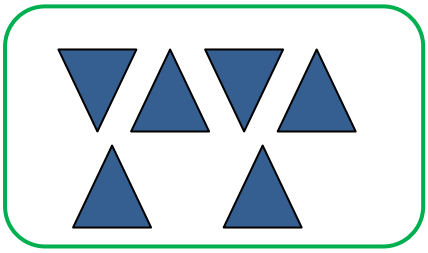

Half

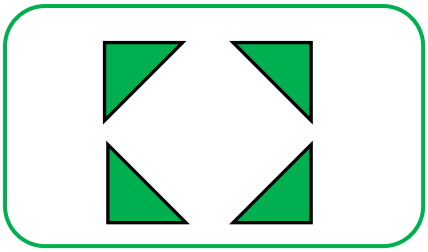

Half

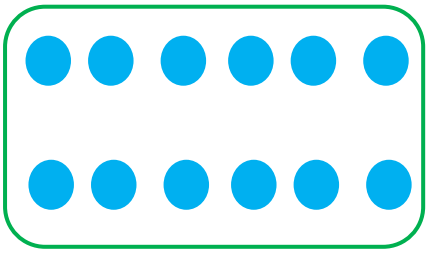

Half

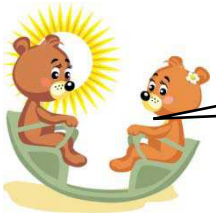

Draw **half** the number of shapes shown in the boxes.

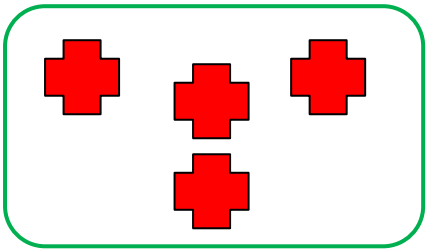

Half

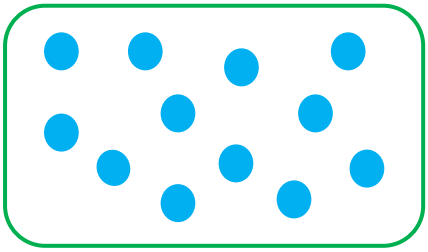

Half

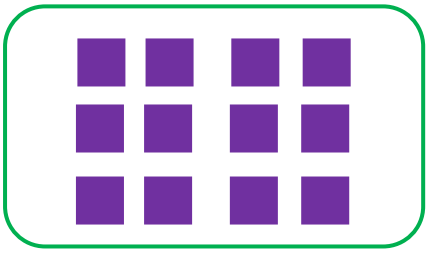

Half

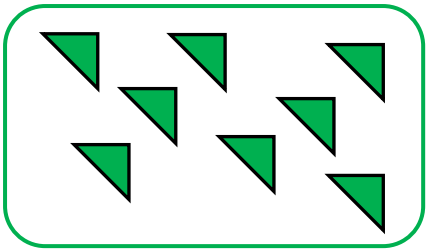

Half

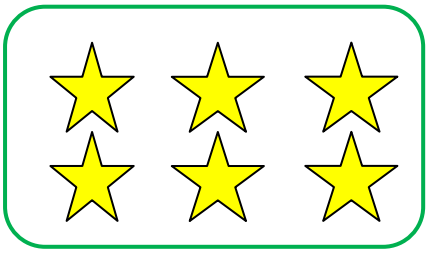

Half