Challenge: Halve the bars of chocolate

Maths worksheets from urbrainy.com

Mmmm!

Imagine a whole bar of chocolate to share equally, just between me and you.

How many ways can you cut it in half?

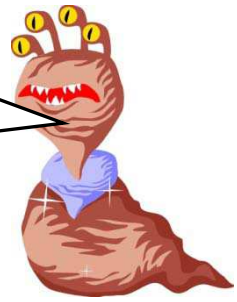

The bar of chocolate has 8 pieces, made up of two rows of four.

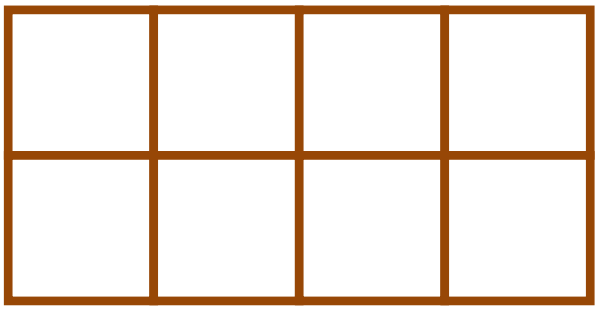

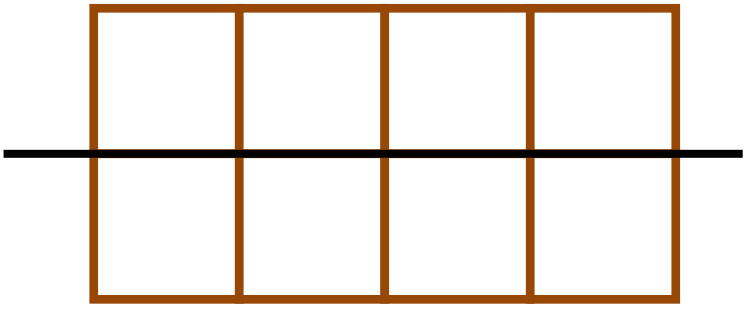

Here is one way of cutting it in half:

Here is another way of cutting it in half:

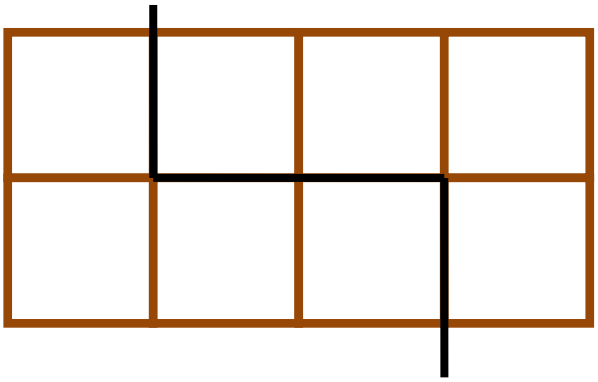

Challenge: Halve the bars of chocolate

Maths worksheets from urbrainy.com

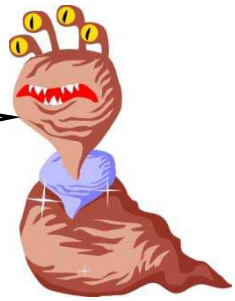

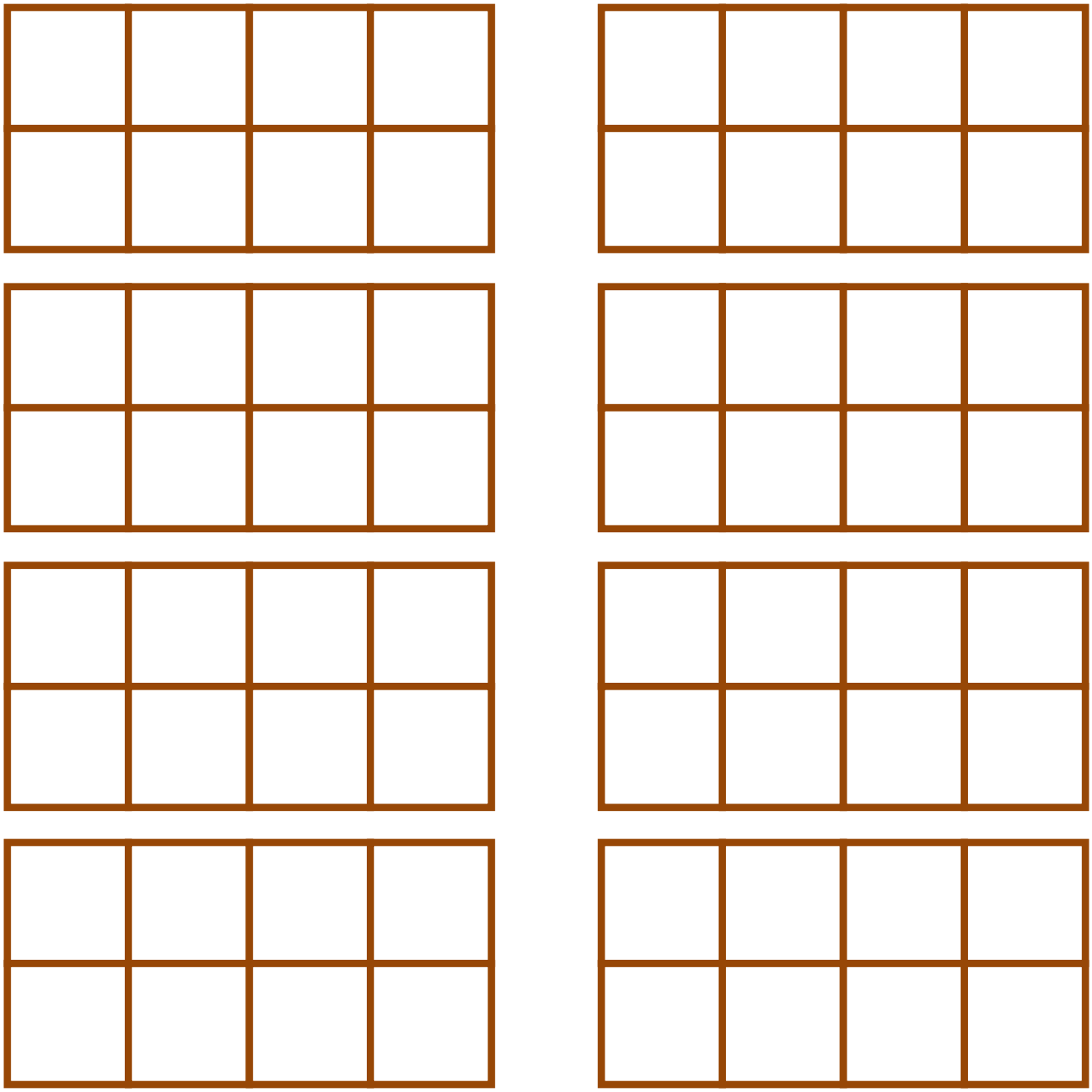

Find as many ways as you can of cutting the bar in half.

Draw your cut lines on the bars below.