How many ways? (Harder)

Maths worksheets from urbrainy.com

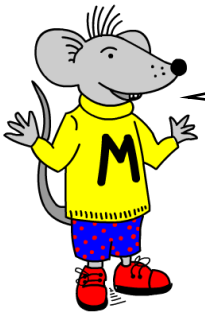

How many ways can you make 7 ladybirds by adding two lots of ladybirds?

I have done one for you.

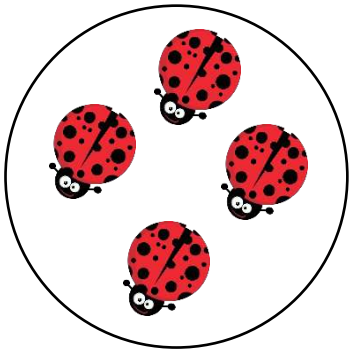

and

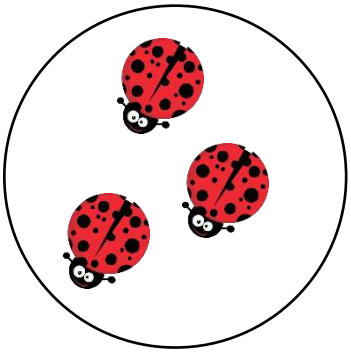

make 7 ladybirds.

and

make 7 ladybirds.

and

make 7 ladybirds.

Name:

© URBrainy.com
some images © Graphics Factory.com

How many ways? (Harder)

Maths worksheets from urbrainy.com

and make 7 ladybirds.

and make 7 ladybirds.

and make 7 ladybirds.

Name:

© URBrainy.com
some images © Graphics Factory.com

How many ways? (Harder)

Maths worksheets from urbrainy.com

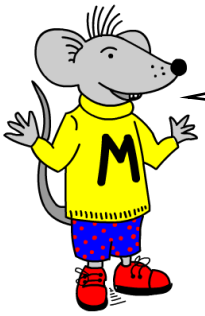

How many ways can you make 8 butterflies by adding two lots of butterflies?

I have done one for you.

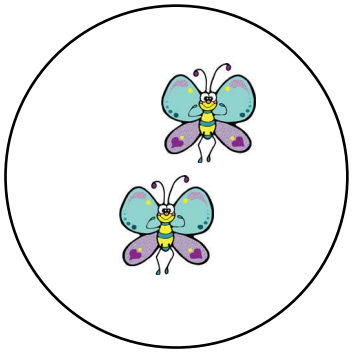

and

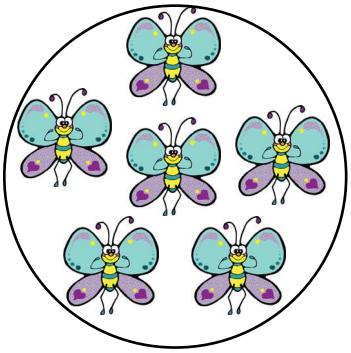

make 8 butterflies.

and

make 8 butterflies.

and

make 8 butterflies.

Name:

© URBrainy.com
some images © Graphics Factory.com

How many ways? (Harder)

Maths worksheets from urbrainy.com

and make 8 butterflies.

and make 8 butterflies.

and make 8 butterflies.

and make 8 butterflies.

Name:

© URBrainy.com
some images © Graphics Factory.com

How many ways? (Harder)

Maths worksheets from urbrainy.com

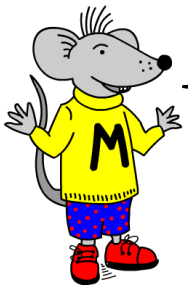

How many ways can you make 9 bees by adding two lots of bees?

I have done one for you.

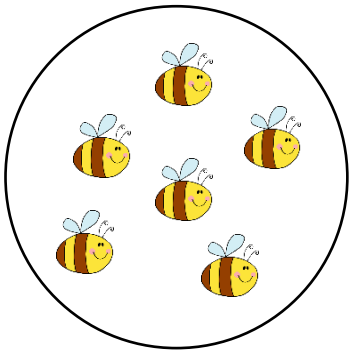

and

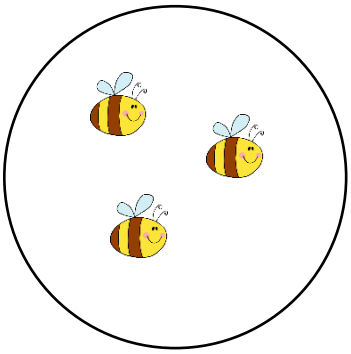

make 9 bees.

and

make 9 bees.

and

make 9 bees.

and

make 9 bees.

Name:

© URBrainy.com
some images © Graphics Factory.com

How many ways? (Harder)

Maths worksheets from urbrainy.com

and make 9 bees.

and make 9 bees.

and make 9 bees.

and make 9 bees.

Name:

© URBrainy.com
some images © Graphics Factory.com