How many ways?

Maths worksheets from youarebrainy.com

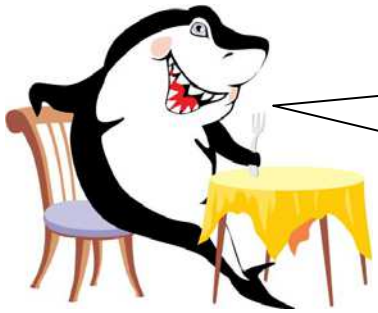

How many ways can you make 4 fish by adding two lots of fish?

I have done one for you.

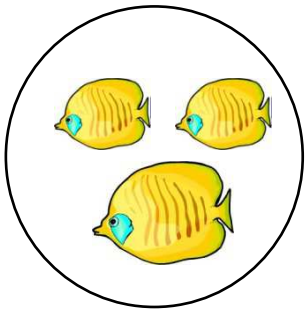

and

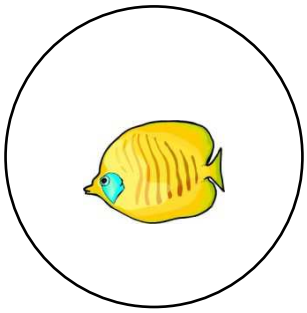

make 4 fish.

and

make 4 fish.

and

make 4 fish.

How many ways?

Maths worksheets from youarebrainy.com

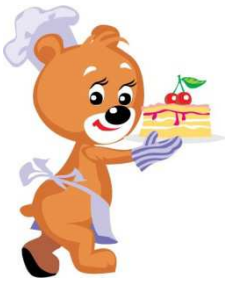

How many ways can you make 5 cakes by adding two lots of cakes?

I have done one for you.

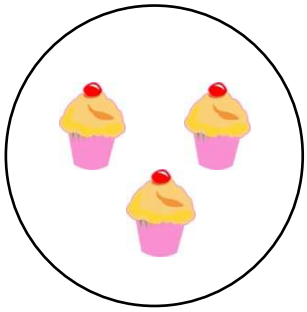

and

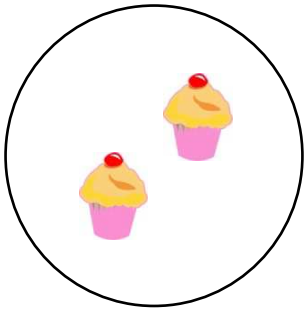

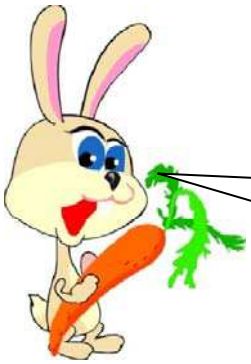

make 5 cakes.

and make 5 cakes.

and make 5 cakes.

and make 5 cakes.

How many ways can you make 6 carrots by adding two lots of carrots?

I have done one for you.

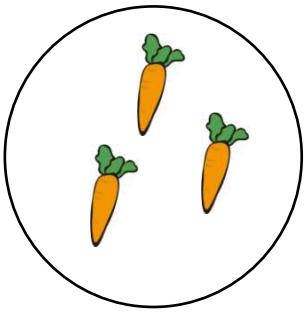

and

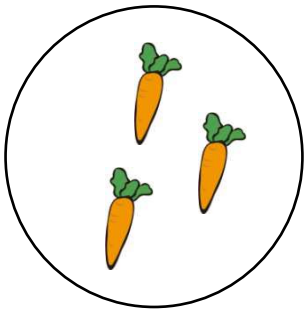

make 6 carrots.

and

make 6 carrots.

and

make 6 carrots.

Continue on the next page.

How many ways?

Maths worksheets from youarebrainy.com

and make 6 carrots.

and make 6 carrots.

and make 6 carrots.

and make 6 carrots.