Read the time to the half hour

Maths worksheets from urbrainy.com

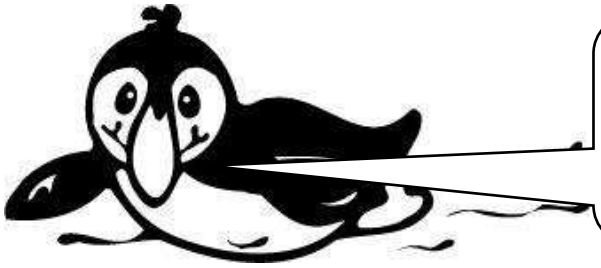

Write down the times shown on these clocks.

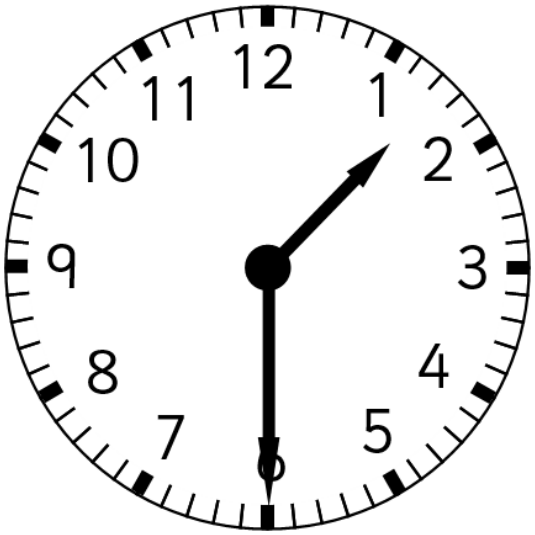

Half past

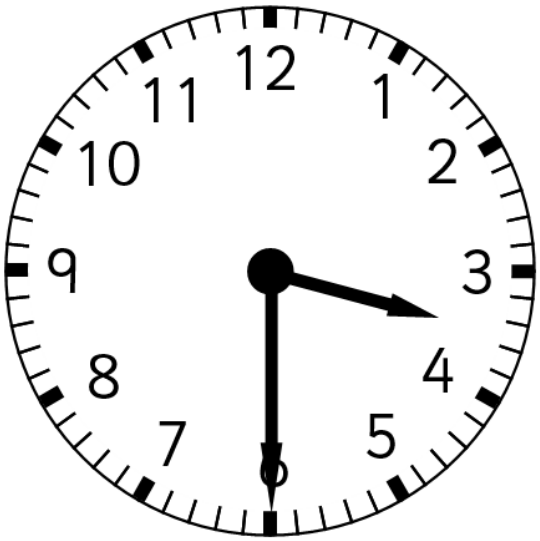

Half past

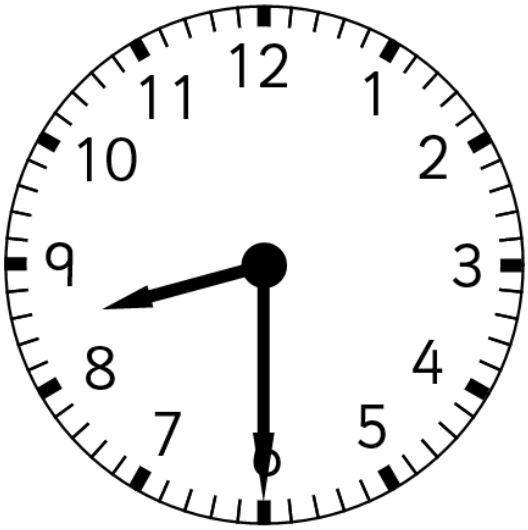

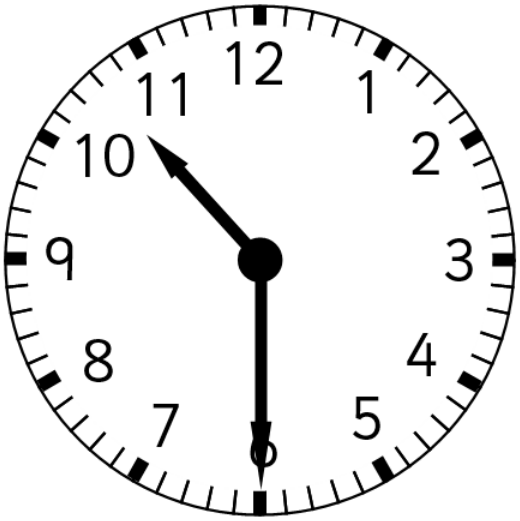

Name:

© URBrainy.com
some images © Graphics Factory.com

Read the time to the half hour

Maths worksheets from urbrainy.com

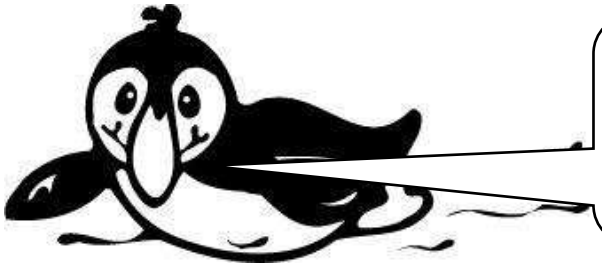

Write down the times shown on these clocks.

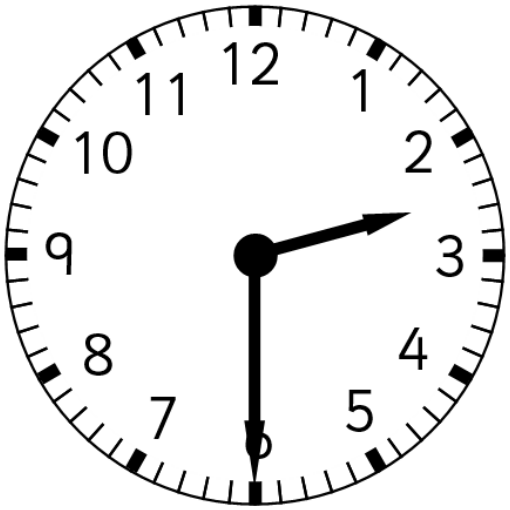

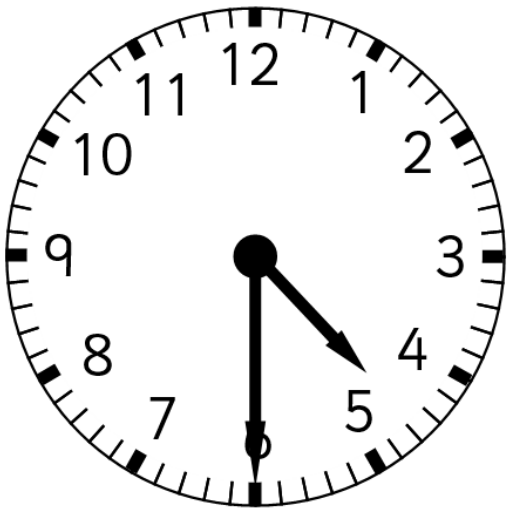

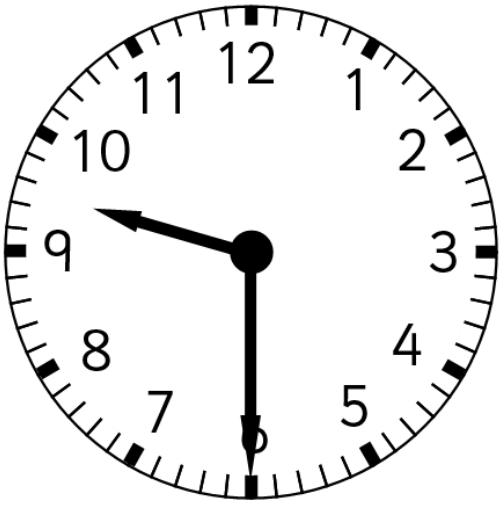

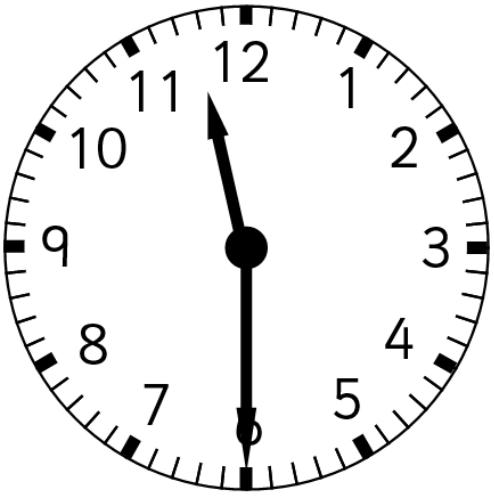

Name:

© URBrainy.com
some images © Graphics Factory.com

Read the time to the half hour

Maths worksheets from urbrainy.com

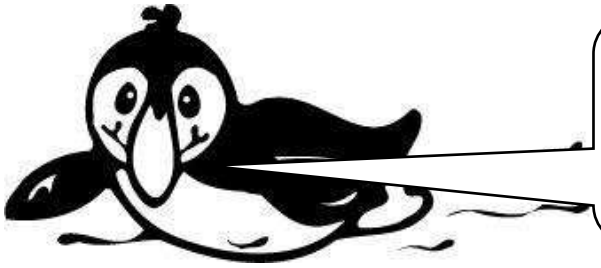

Draw the hands on the clocks to show these times.

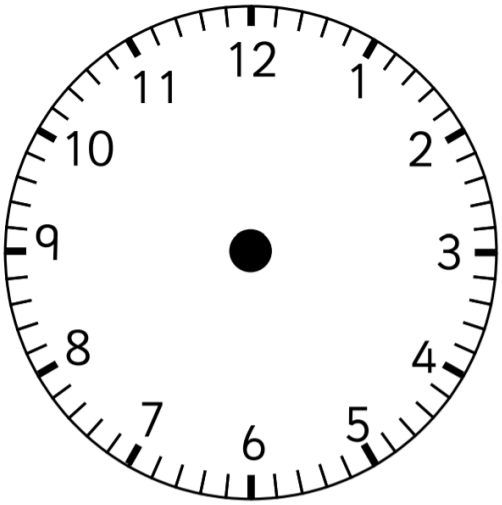

Half past two.

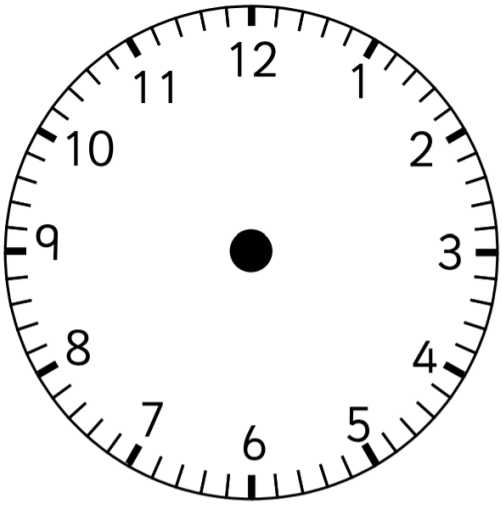

Half past ten.

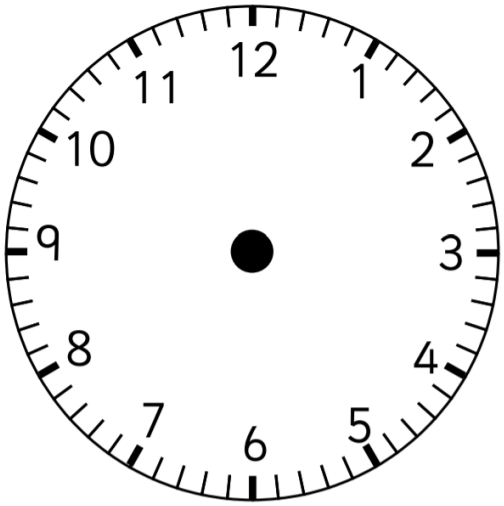

Half past eight.

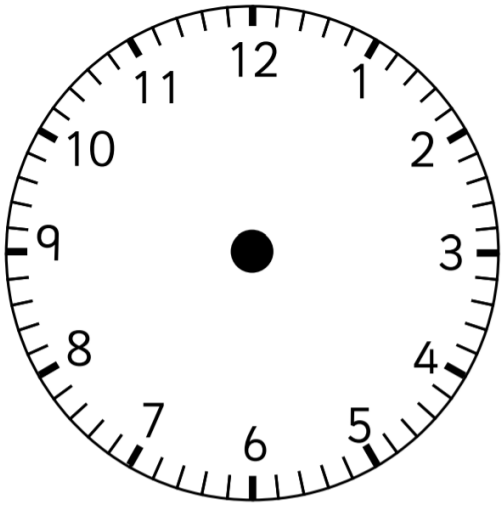

Half past four.

Name:

© URBrainy.com
some images © Graphics Factory.com

Read the time to the half hour

Maths worksheets from urbrainy.com

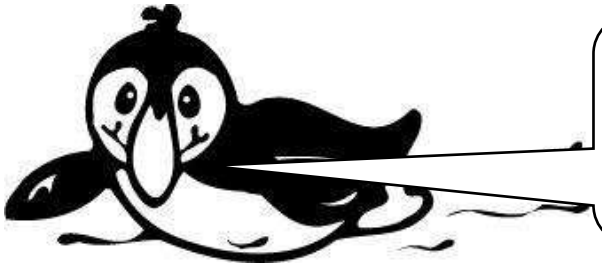

Draw the hands on the clocks to show these times.

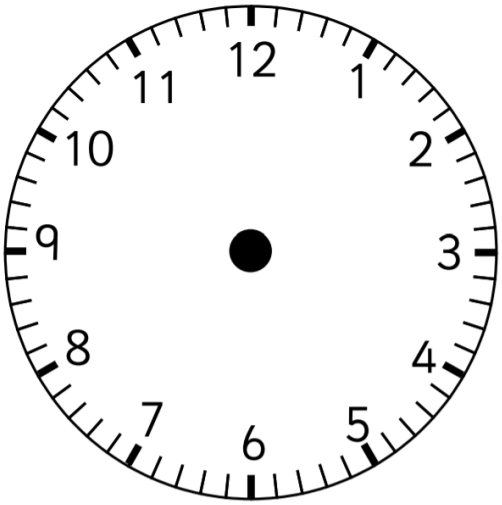

Half past three.

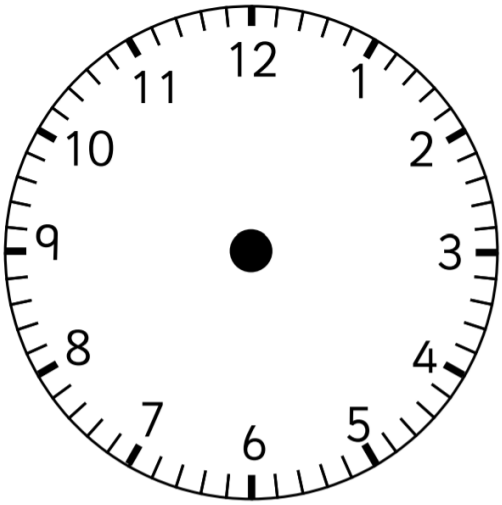

Half past five.

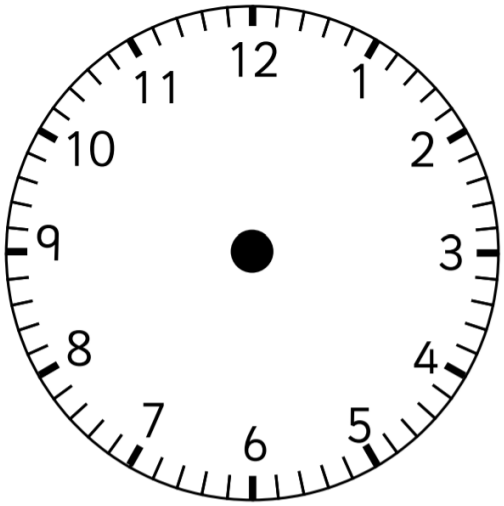

Half past seven.

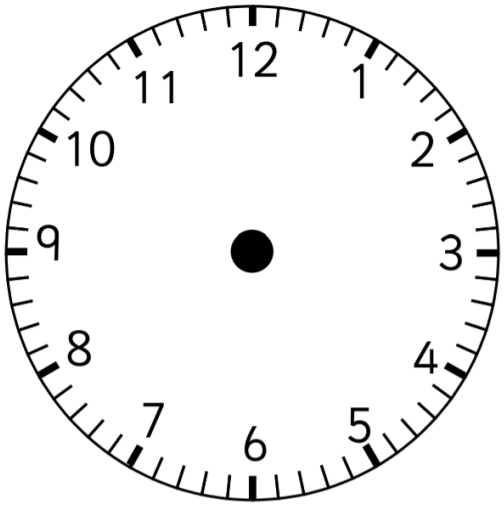

Half past eleven.

Name:

© URBrainy.com
some images © Graphics Factory.com

Answers:

Page 1

Half past one. Half past three.
Half past eight. Half past ten.

Page 2

Half past two. Half past four.
Half past nine. Half past eleven.

© URBrainy.com
some images © Graphics Factory.com